Starter Problem

Two Green Triangles

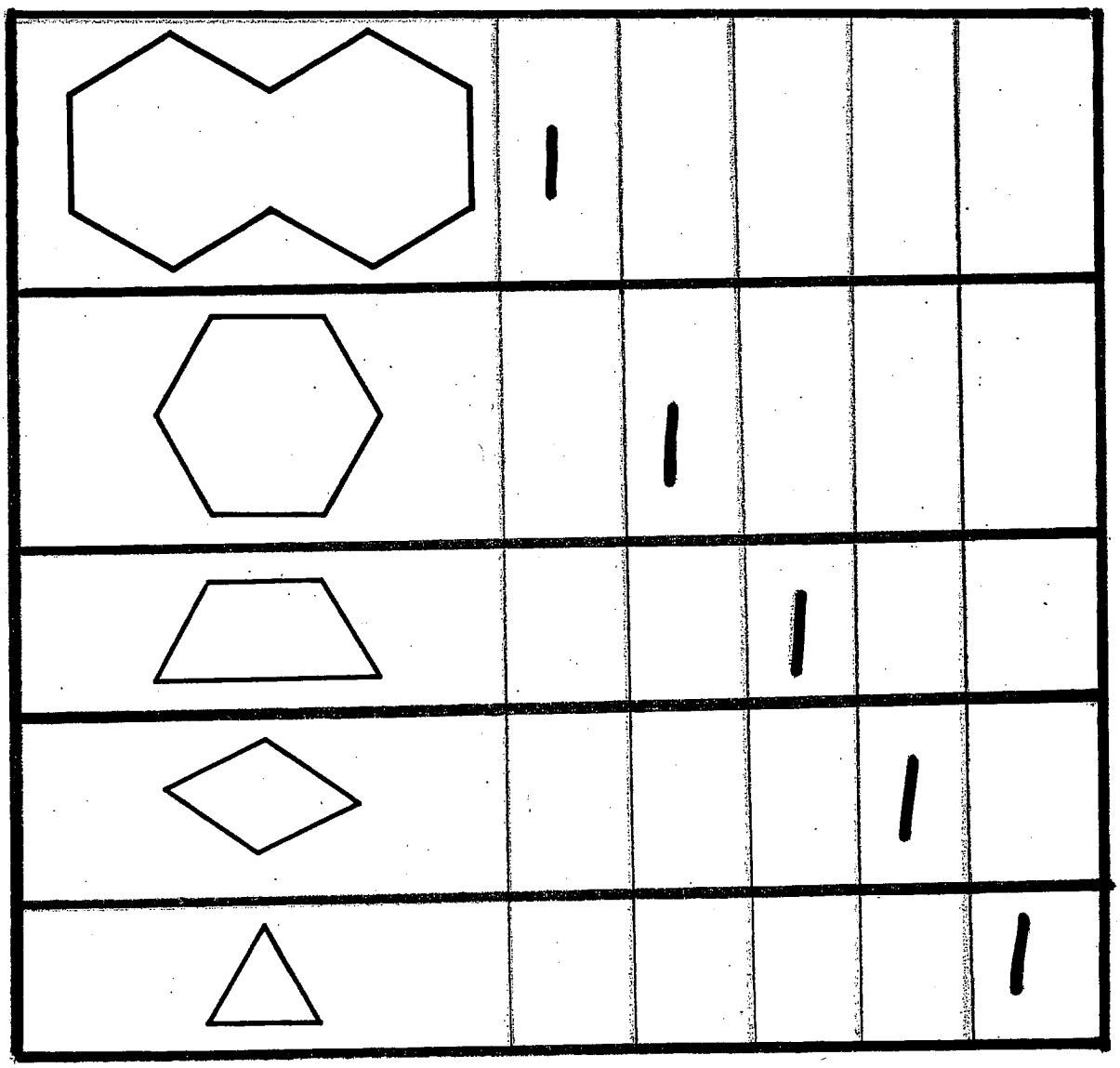

Use your knowledge of the relationship of the hexagon, trapezoid, blue parallelogram, and triangle shapes in the pattern block sets to complete the chart below.

The boxes that have a "1" written in them mean that the area of the shape is equal to one whole.