Chickens on a Scale

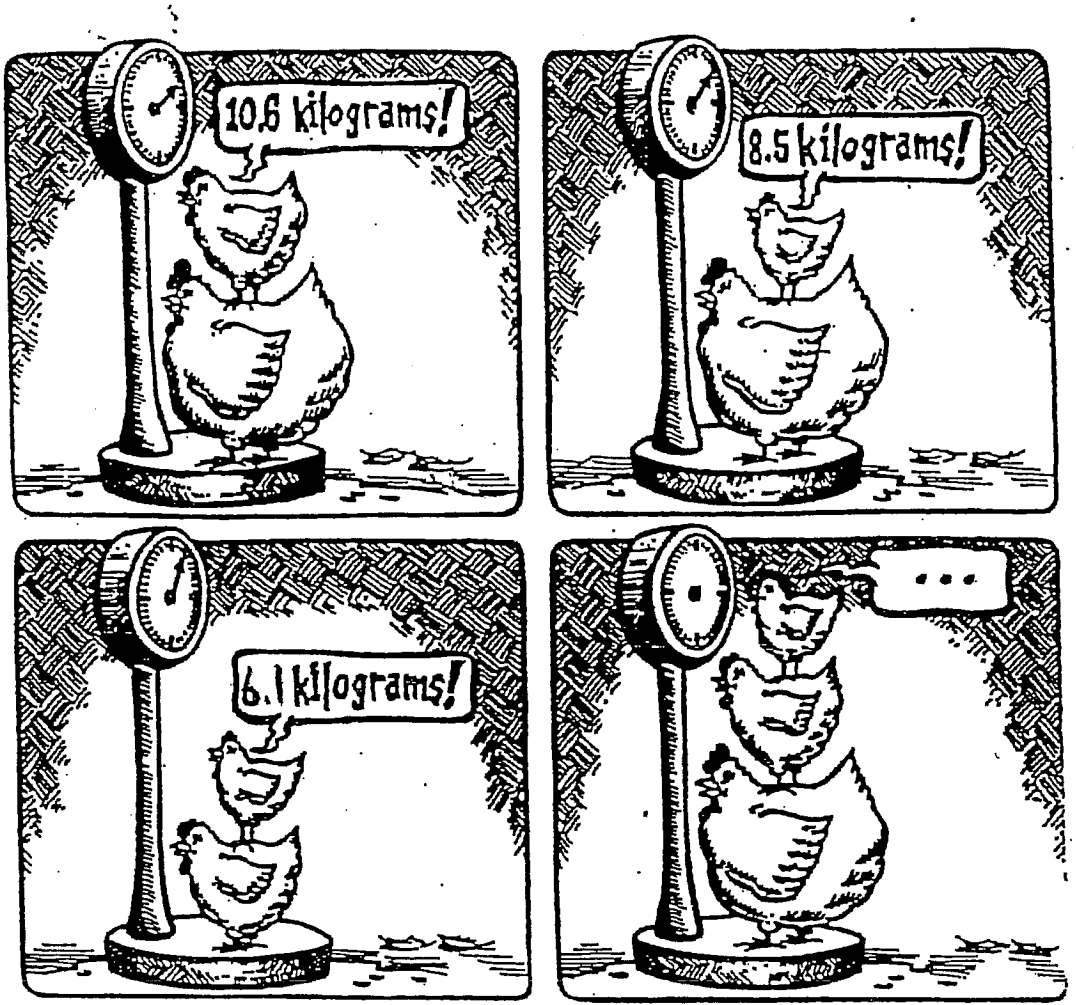

Chickens on a Scale

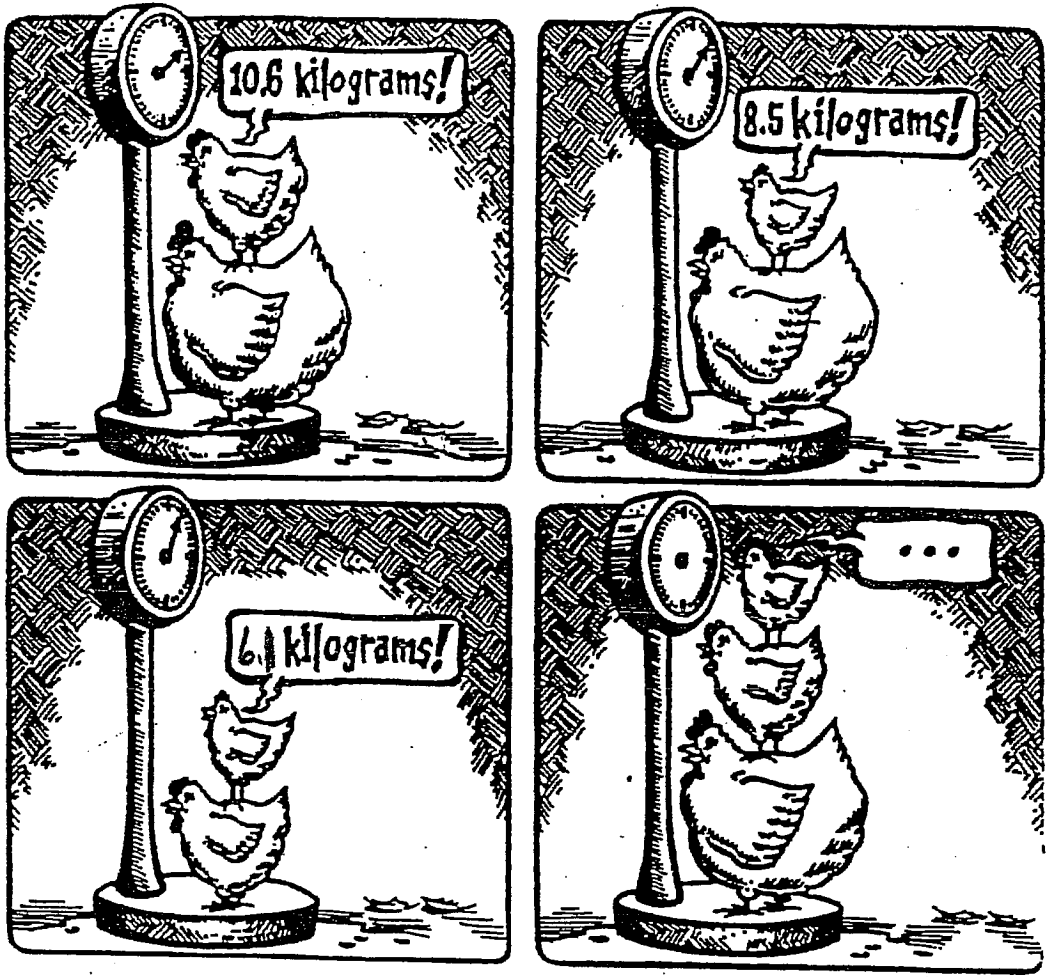

Three chickens are weighed in pairs. The first pair weighs 10.6 kilograms (kg.), the second pair weighs 8.5 kg., and the third pair weighs 6.1 kg.

What would the scale read if all three chickens were weighed at the same time?

How many kilograms does each chicken weigh?